Name _____ February 14, 2020

Alg1 Q3 Test 2 Review Test: Friday, 2/28 Due: Thursday, 2/27

# Part I: Solve each system GRAPHICALLY and check!

1)

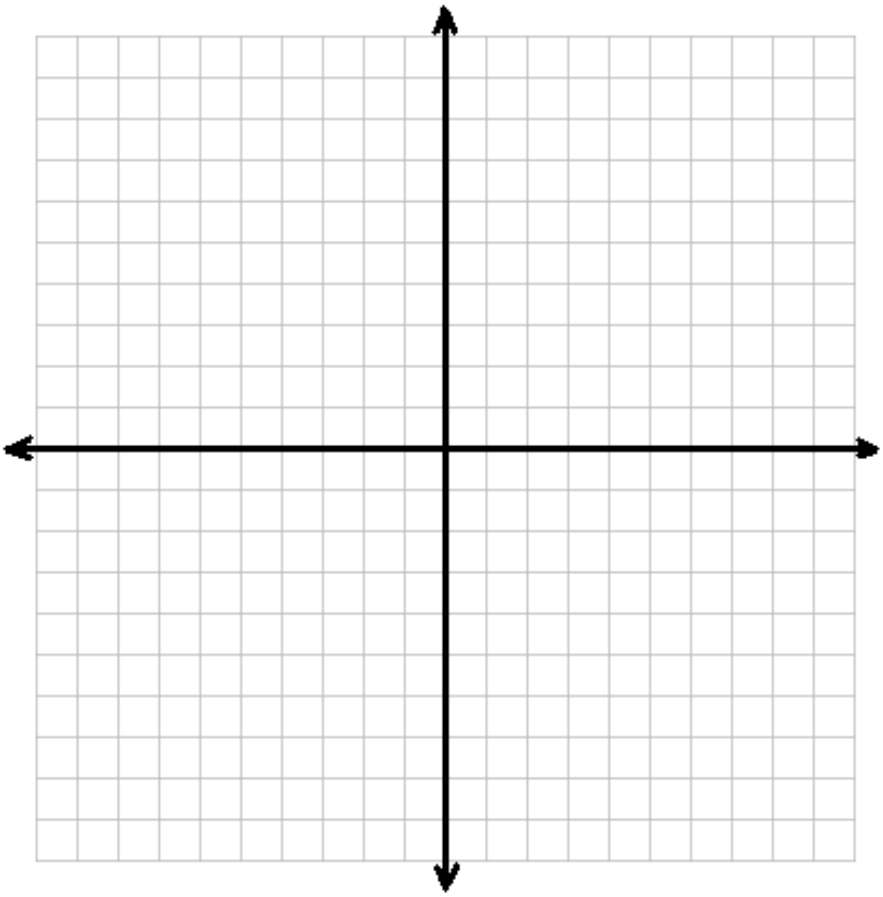

$y - 10 = -4(x + 4)$

$18x - 27y = -216$

Name _____ February 14, 2020

Alg1 Q3 Test 2 Review Test: Friday, 2/28 Due: Thursday, 2/27

2)

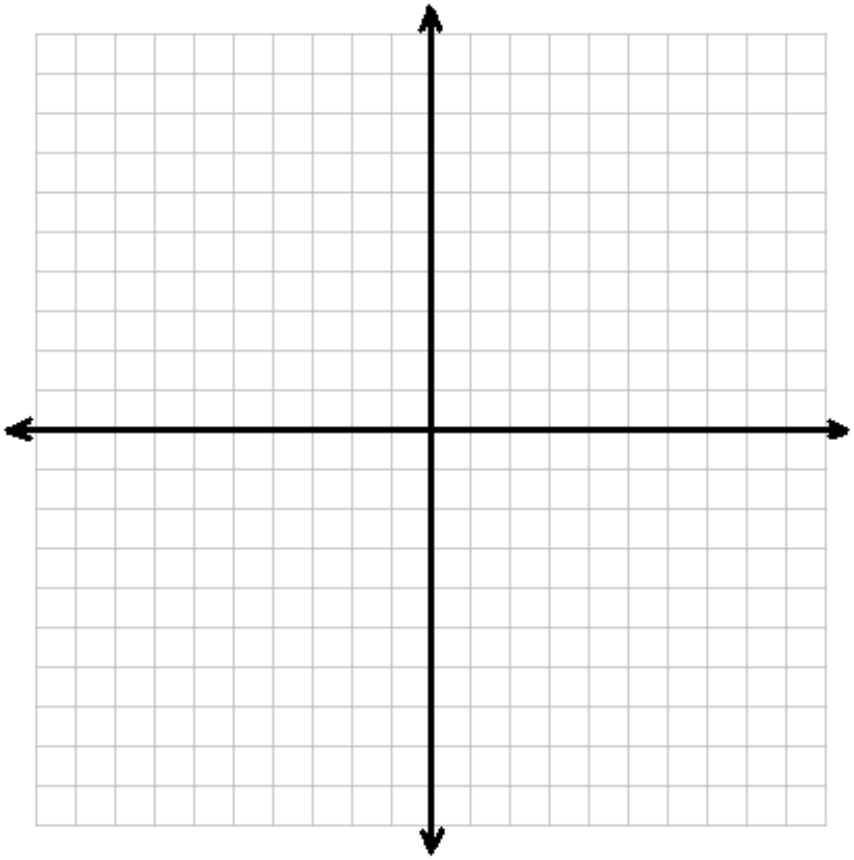

$y - 2 = -\frac{3}{4}(x - 4)$

$28x - 14y = 84$

Name _____ February 14, 2020

Alg1 Q3 Test 2 Review Test: Friday, 2/28 Due: Thursday, 2/27

3)

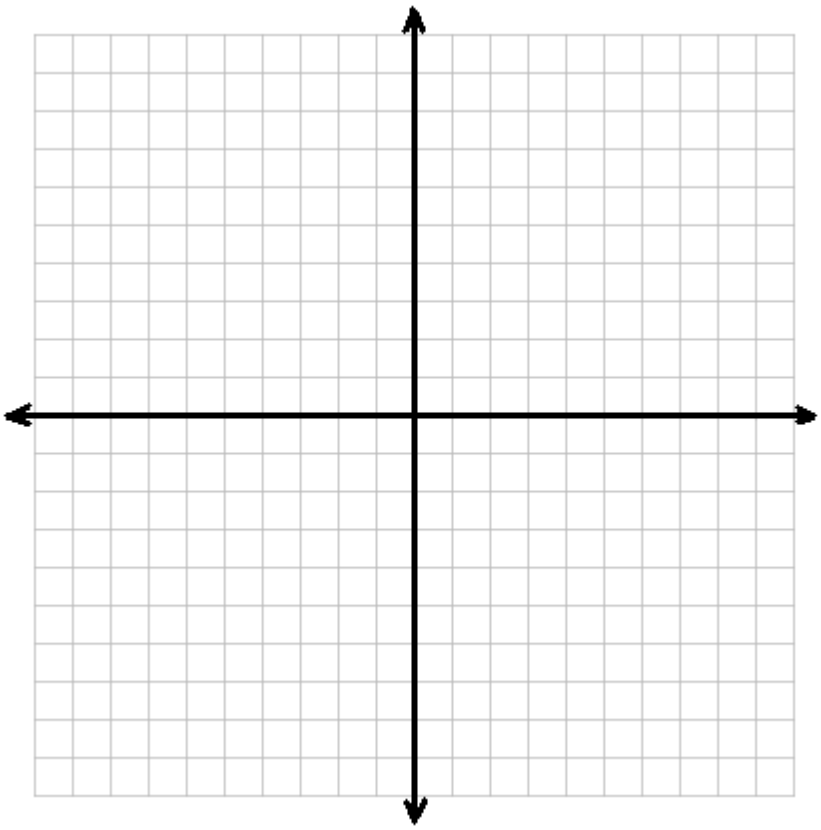

$x = -5$

$8x + 20y = 40$

Name _____ February 14, 2020

Alg1 Q3 Test 2 Review Test: Friday, 2/28 Due: Thursday, 2/27

4)

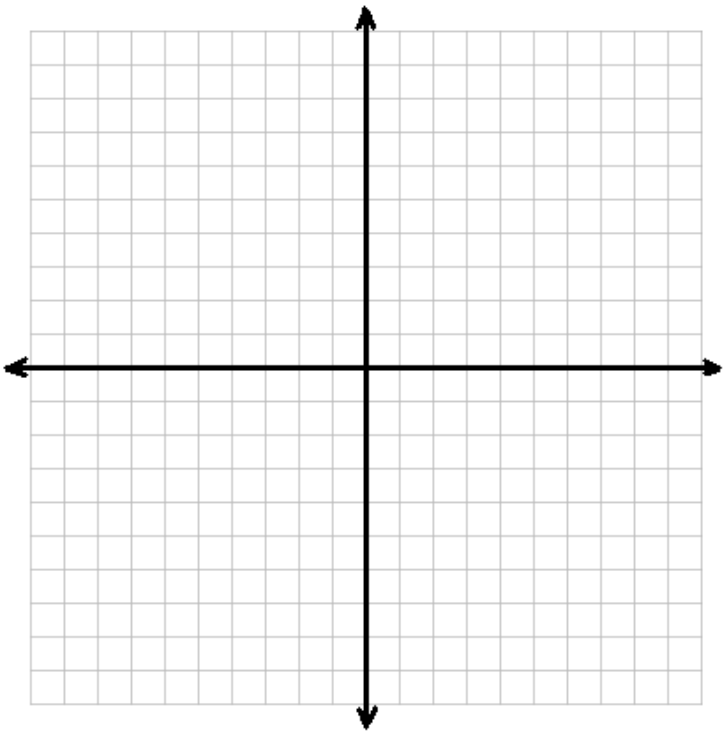

$27x + 9y = 27$

$y + 7 = -2(x - 6)$

Name _____ February 14, 2020

Alg1 Q3 Test 2 Review Test: Friday, 2/28 Due: Thursday, 2/27

5)

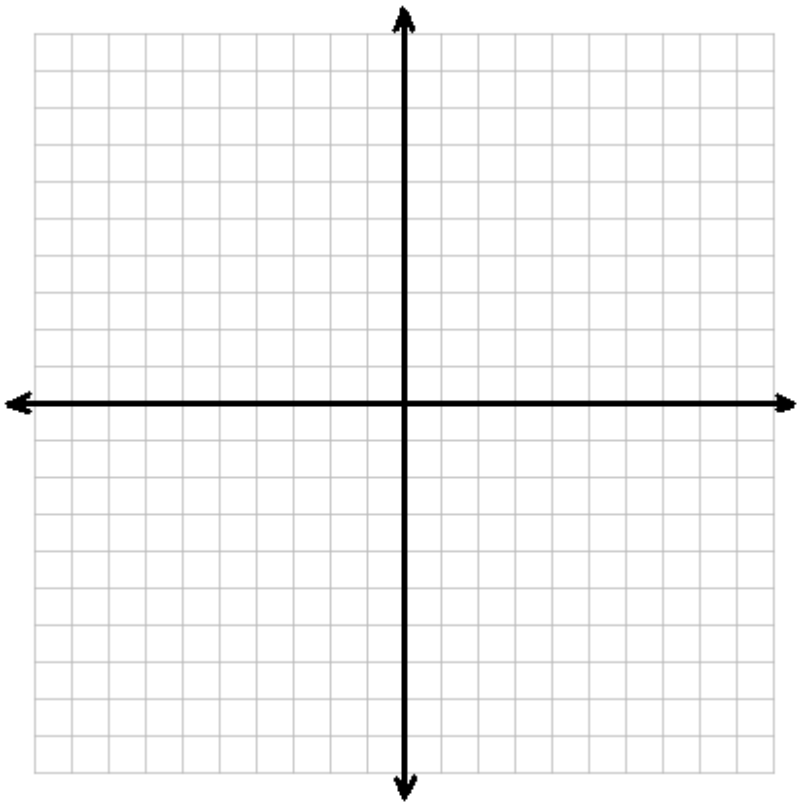

$y = 6$

$y + 9 = (3/2)(x + 6)$

Name _____ February 14, 2020

Alg1 Q3 Test 2 Review Test: Friday, 2/28 Due: Thursday, 2/27

6)

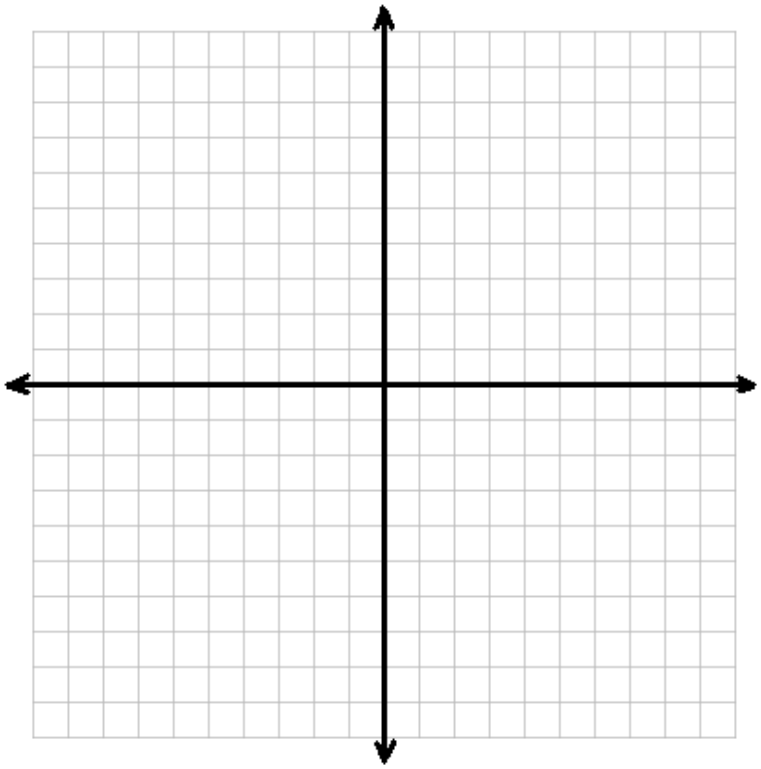

$11x + 11y = 44$
$12x - 36y = 144$

Name _____ February 14, 2020

Alg1 Q3 Test 2 Review Test: Friday, 2/28 Due: Thursday, 2/27

# Part II: Systems by Substitution (linear/linear)

1) $y = 3x - 8$
   $6x - 5y = -5$

2) $x = 2y + 11$
   $5x + 8y = 127$

Name _____ February 14, 2020

Alg1 Q3 Test 2 Review Test: Friday, 2/28 Due: Thursday, 2/27

3) $4x + y = 14$
$12x - 7y = -118$

4) $x - 9y = -14$
$7x + 6y = -144$

Name _____ February 14, 2020

Alg1 Q3 Test 2 Review Test: Friday, 2/28 Due: Thursday, 2/27

# Section III: Systems by Elimination

1) $8x - 3y = -123$
$11x - 4y = -171$

2) $6x - 5y = -42$
$-9x + 8y = 67$

Name _____ February 14, 2020

Alg1 Q3 Test 2 Review Test: Friday, 2/28 Due: Thursday, 2/27

3) $5x - 9y = 98$
$4x = 7y + 76$

4) $4x + 10y = -40$
$5y = 6x + 68$

5) $7x + 11y = -154$
$11x - 7y = 98$

# Answer Key:

## Part I:

1) (-3,6)
2) (4,2)
3) (-5,4)
4) (-2,9)
5) (4,6)
6) (6,-2)

## Part II:

***1) (5,7) 2) (19,4) 3) (- ½ , 16) 4) (-20, - ⅔)***

## Part III:

***1) (-21, -15) 2) (-⅓, 8) 3) (-2,-12)*** **4) (-11, ⅖) 5) (0, -14)**

Name _____ February 14, 2020

Alg1 Q3 Test 2 Review Test: Friday, 2/28 Due: Thursday, 2/27